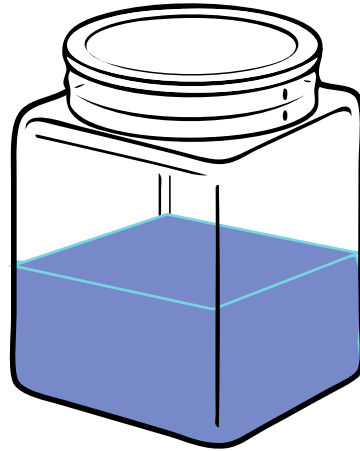
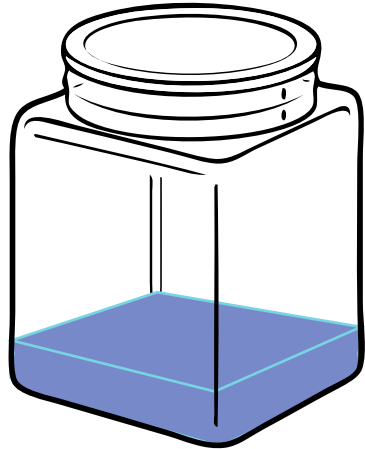




Empty and full



empty



nearly empty

half full

nearly full

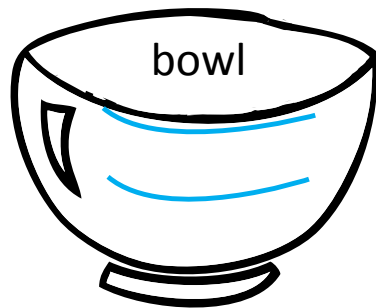

full

# Comparing capacities



Draw a line from each container to show many cupfuls it holds.

Write the containers in order from the least capacity to the greatest capacity.



4 cupfuls

6 cupfuls

8 cupfuls

2 cupfuls

Measuring words

*half full*

*full*

*nearly full*

*half empty*

*half empty*

*empty*